Free Printables @

atozteacherstuff.com

Squirrel Acorn Math Mat

Place the correct number of acorns on the math mats to solve the math problems.

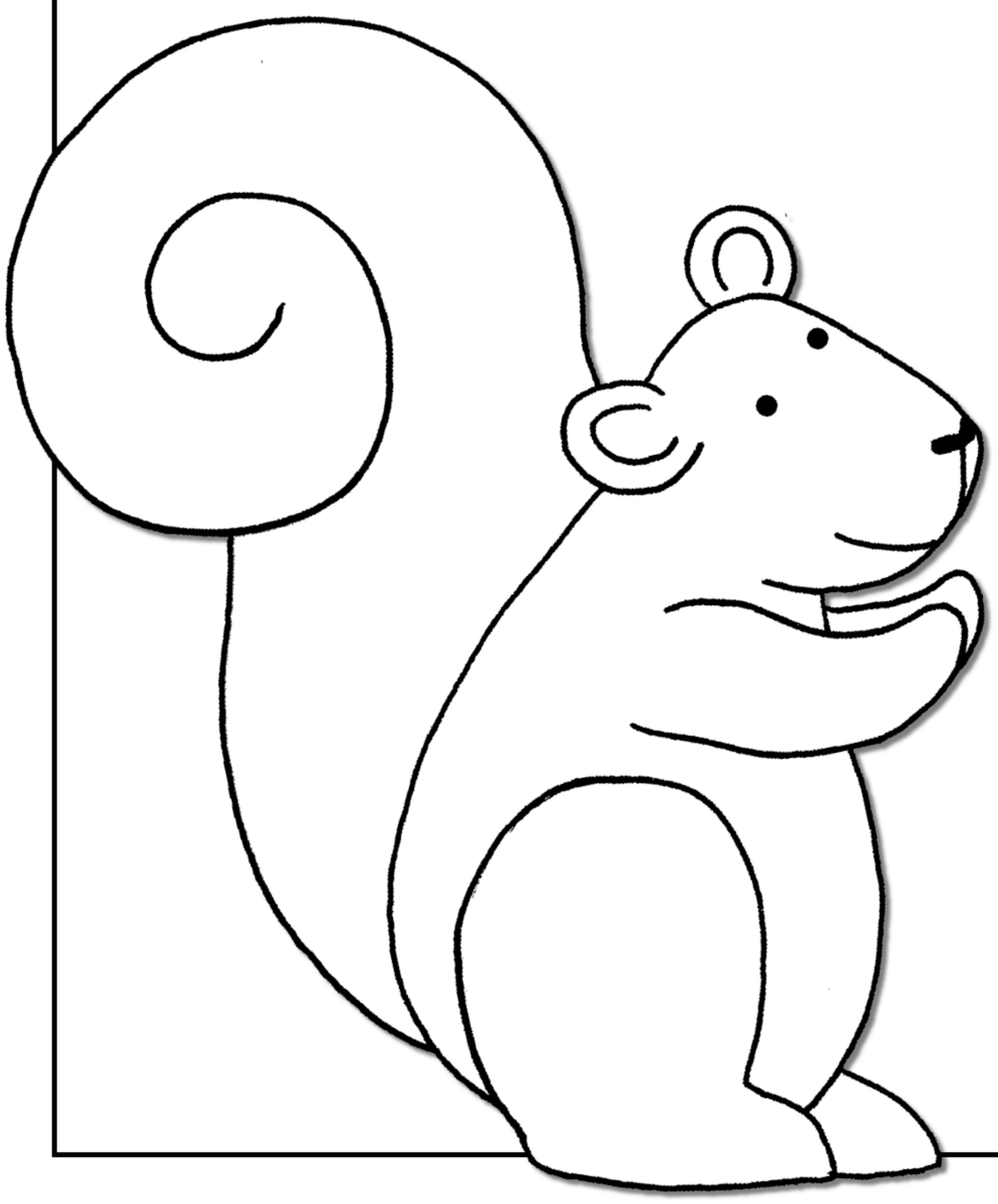

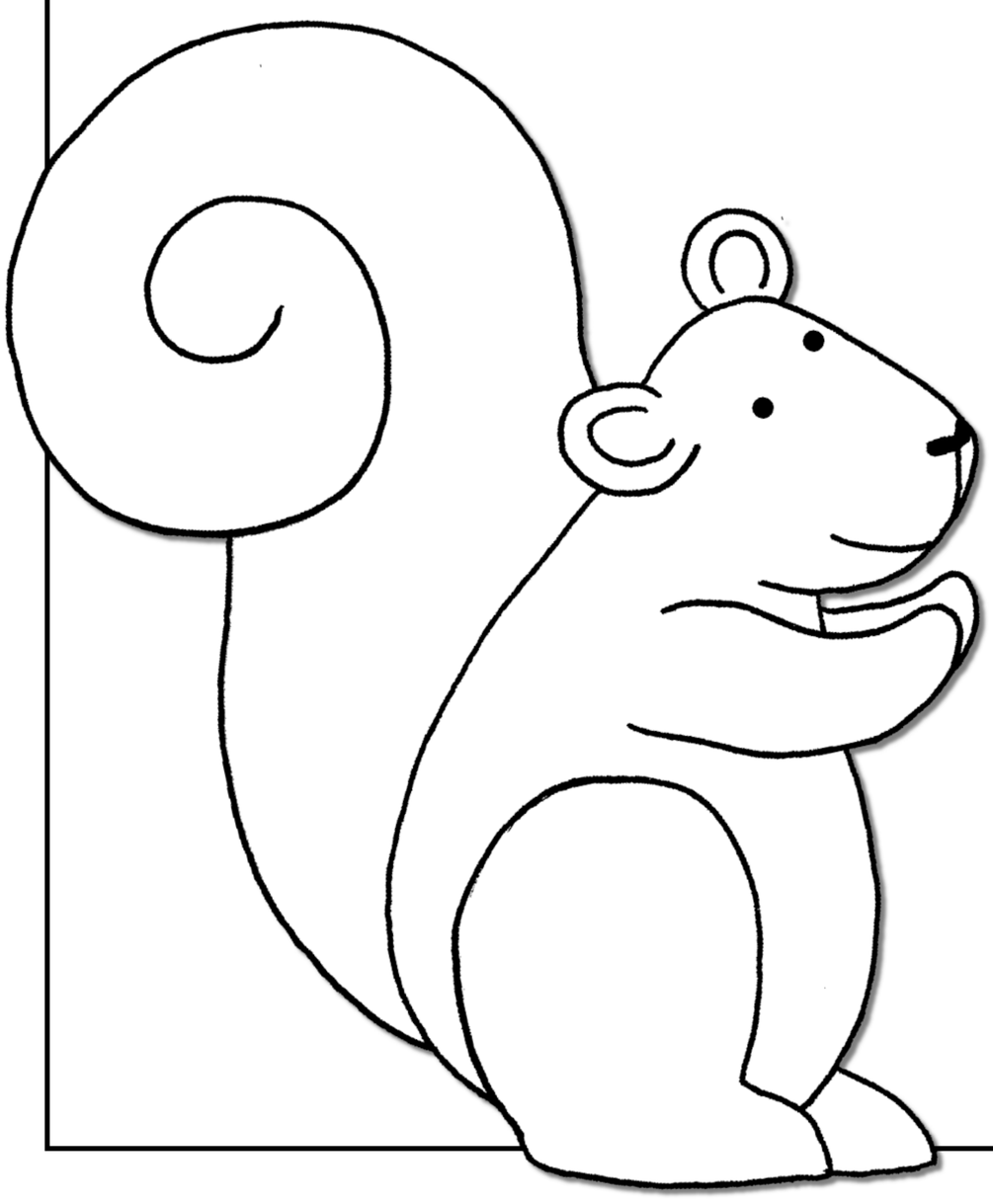

5

\+ 7

_____

8

\+ 9

_____

© A to Z Teacher Stuff, LLC All Rights Reserved.

Free Printables @

atozteacherstuff.com

Squirrel Acorn Math Mat

Place the correct number of acorns on the math mats to solve the math problems.

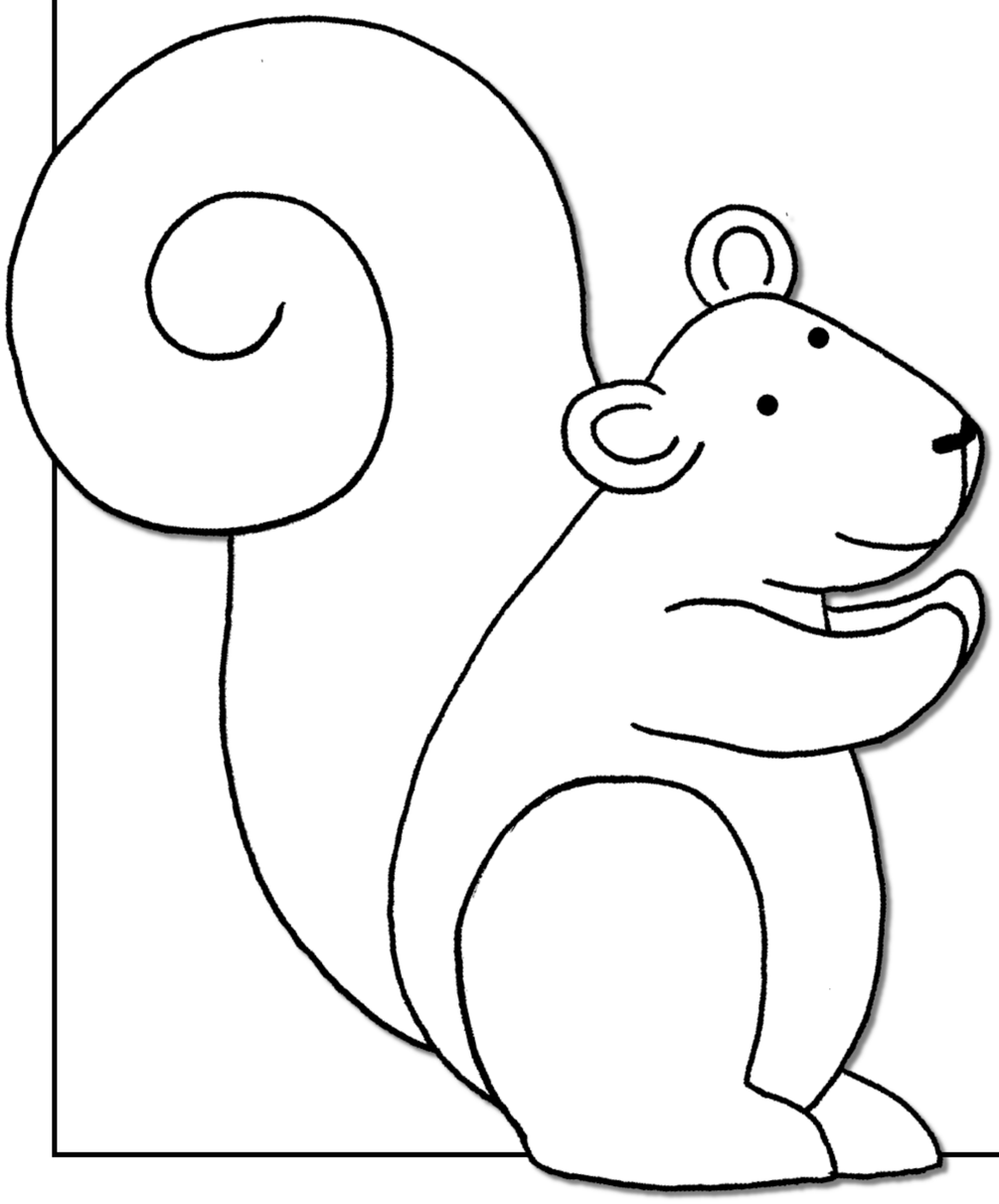

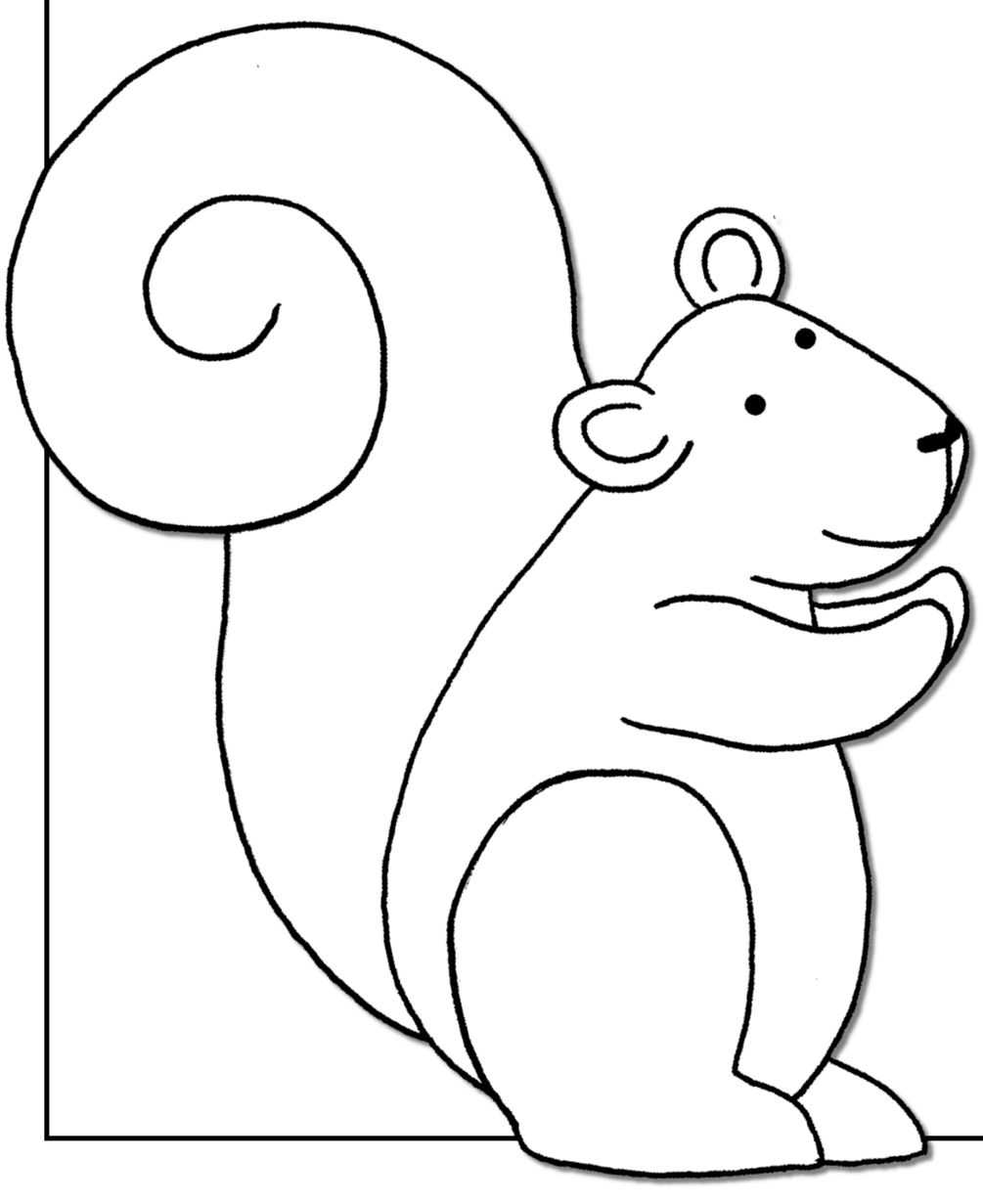

8

\+ 8

_____

5

\+ 6

_____

© A to Z Teacher Stuff, LLC All Rights Reserved.

Free Printables @

atozteacherstuff.com

Squirrel Acorn Math Mat

Place the correct number of acorns on the math mats to solve the math problems.

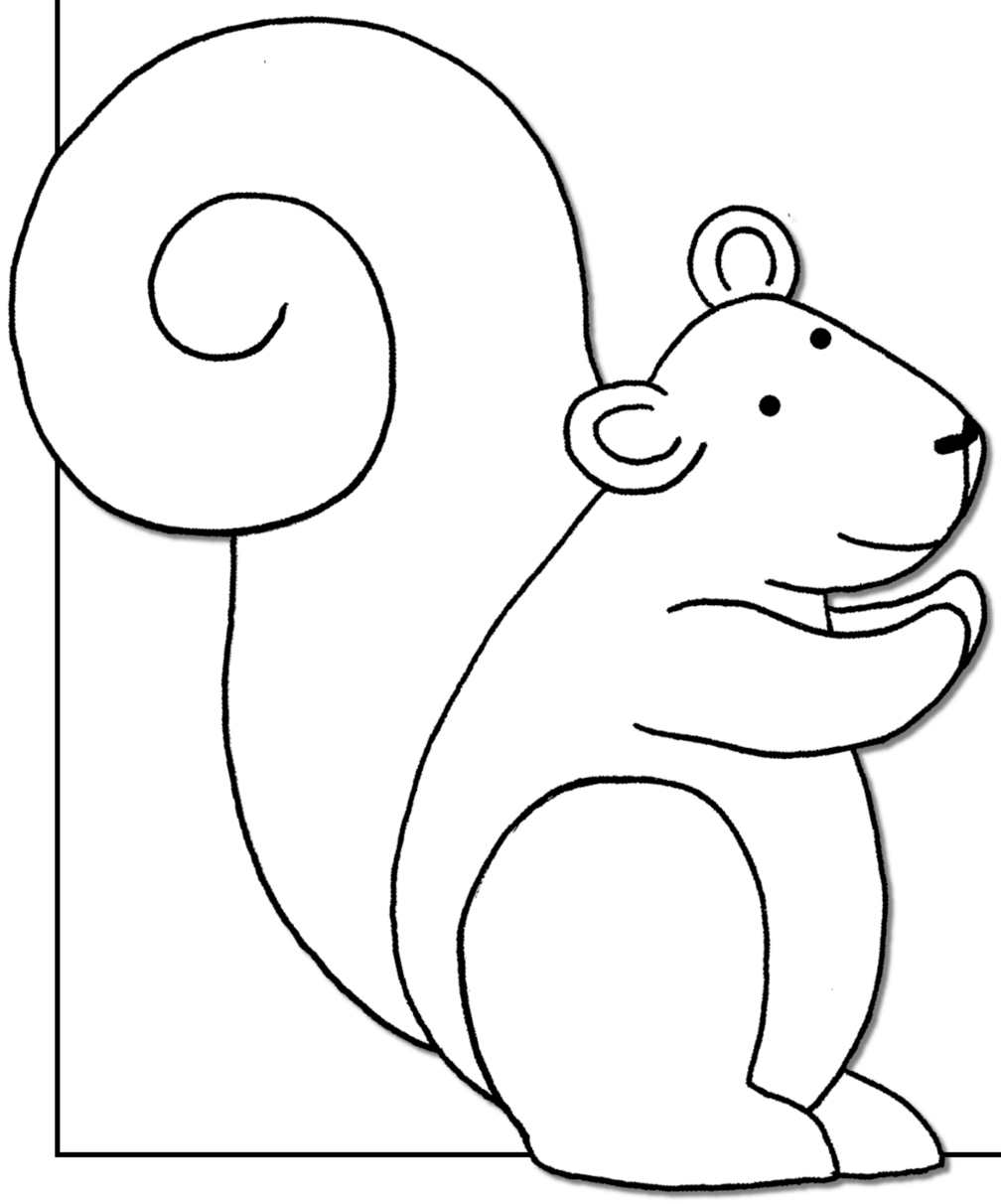

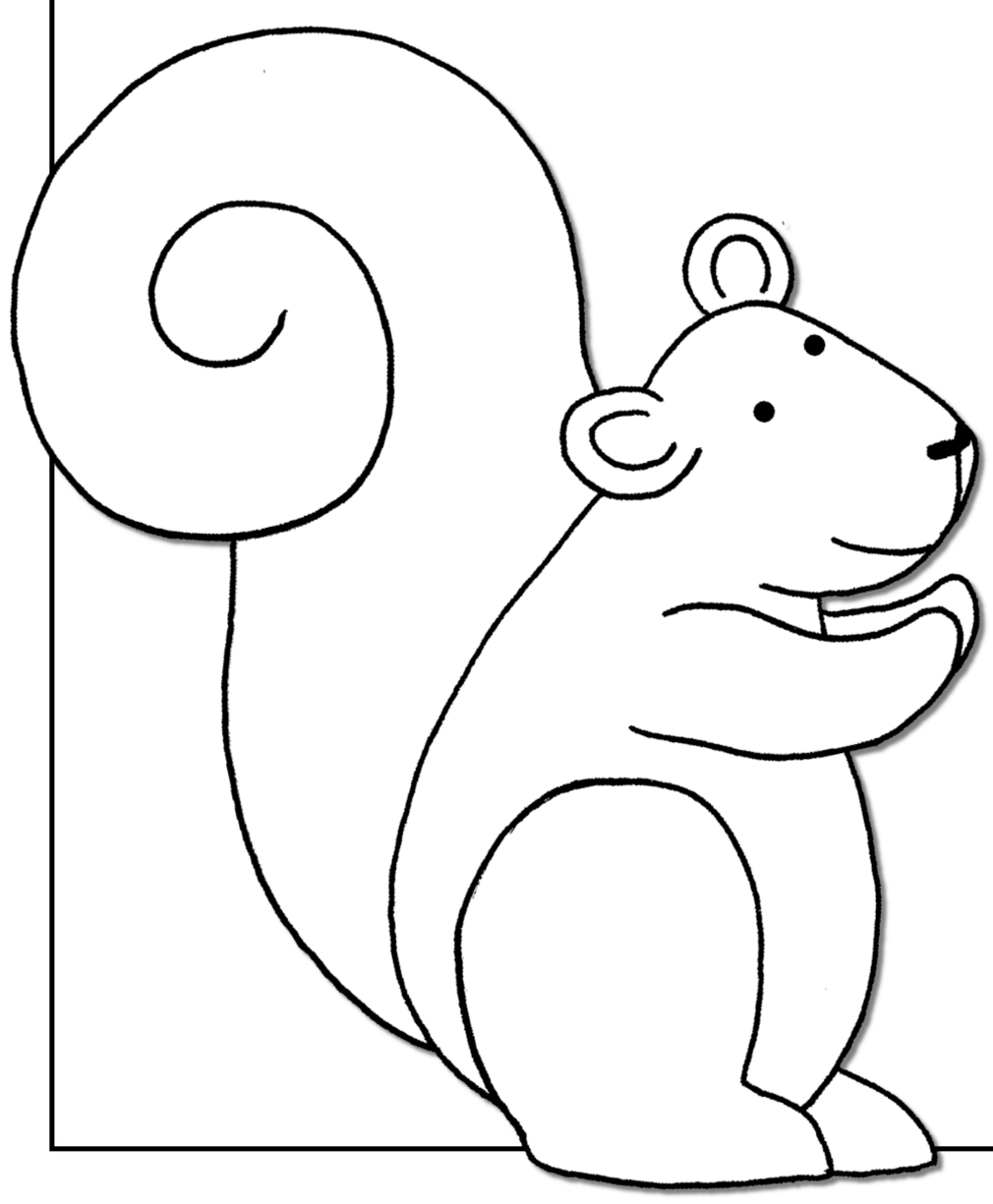

6

\+ 4

_____

3

\+ 4

_____

© A to Z Teacher Stuff, LLC All Rights Reserved.

Free Printables @

atozteacherstuff.com

Squirrel Acorn Math Mat

Place the correct number of acorns on the math mats to solve the math problems.

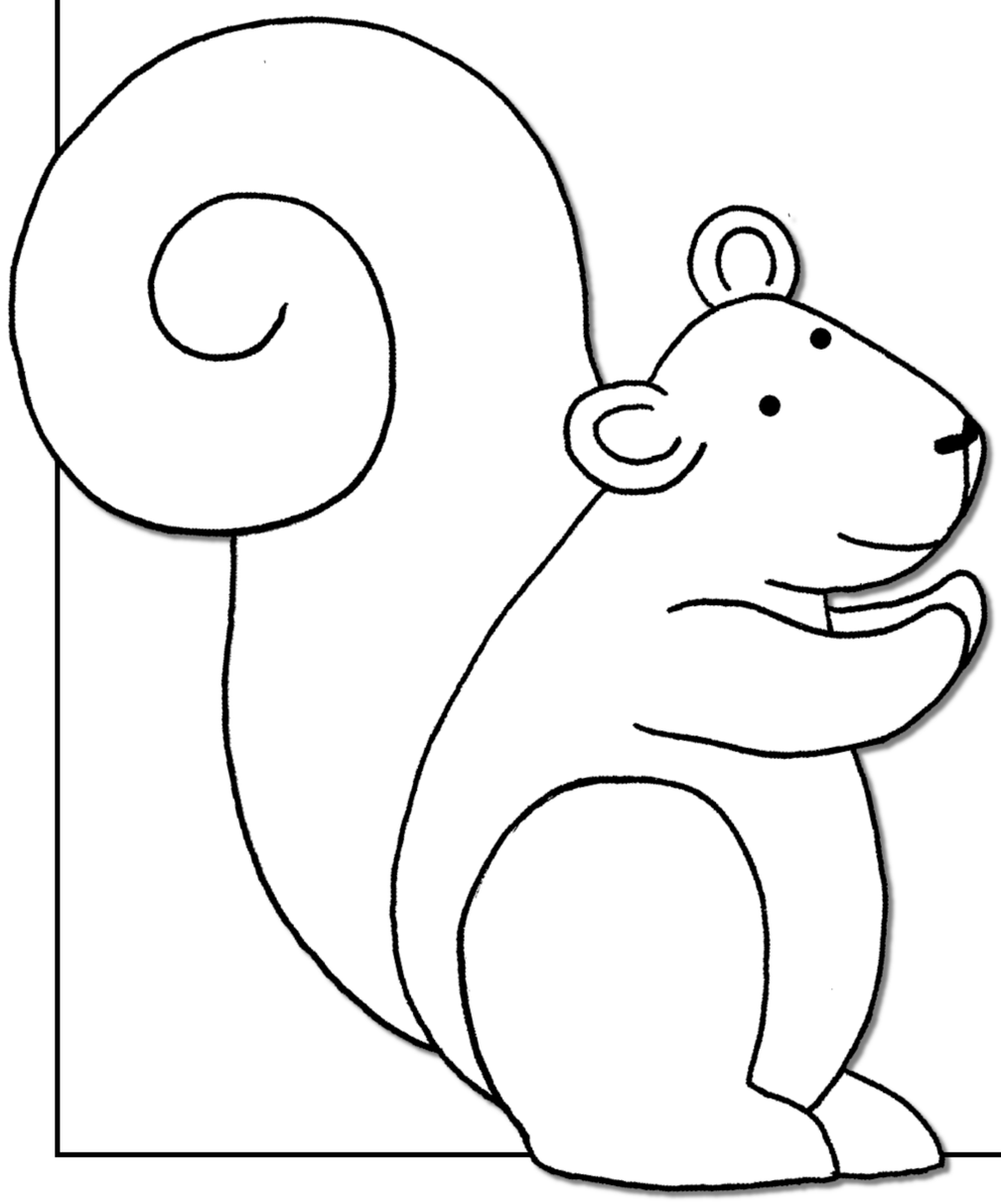

12

\+ 7

_____

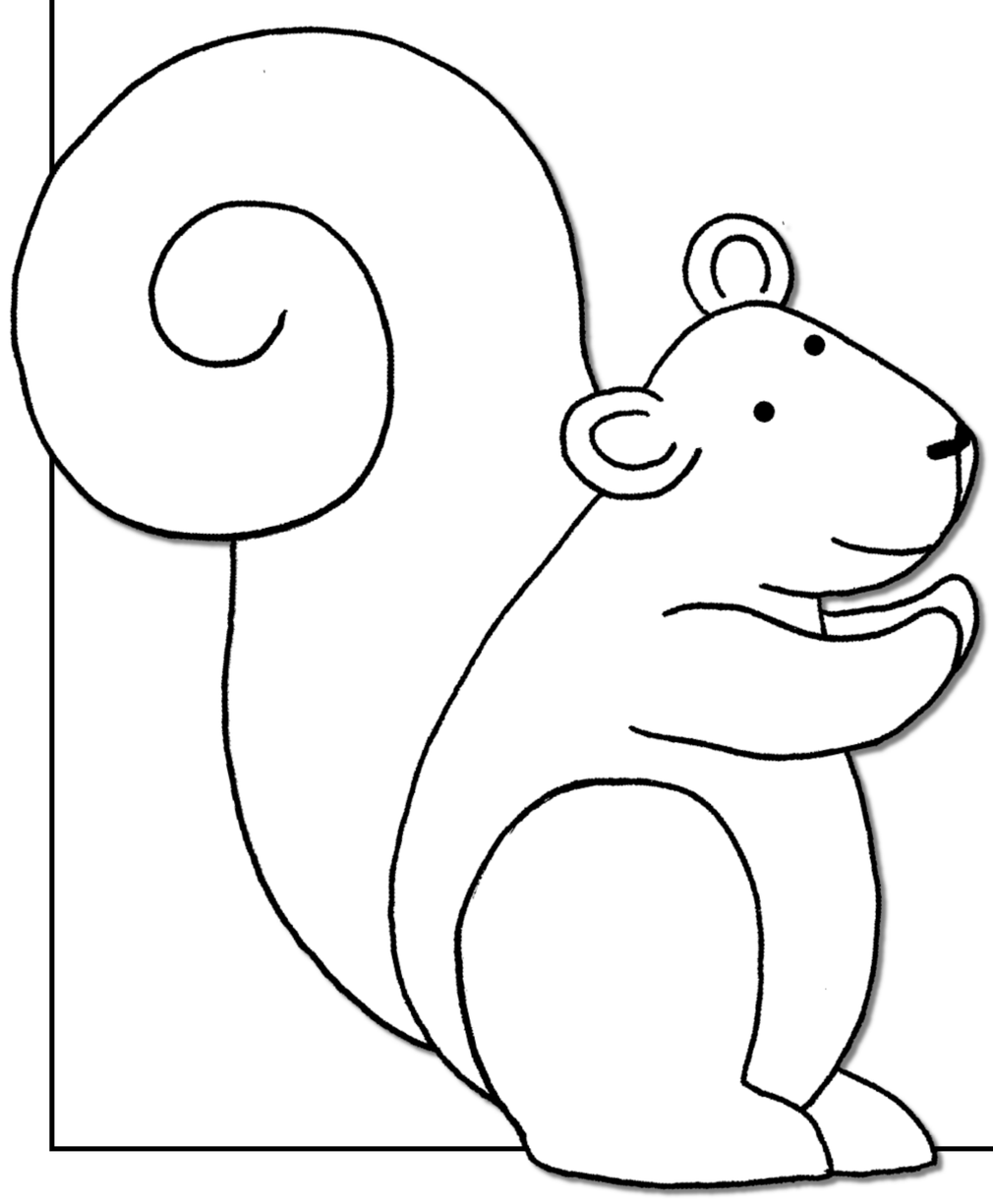

18

\+ 4

_____

© A to Z Teacher Stuff, LLC All Rights Reserved.

Free Printables @

atozteacherstuff.com

Squirrel Acorn Math Mat

Place the correct number of acorns on the math mats to solve the math problems.

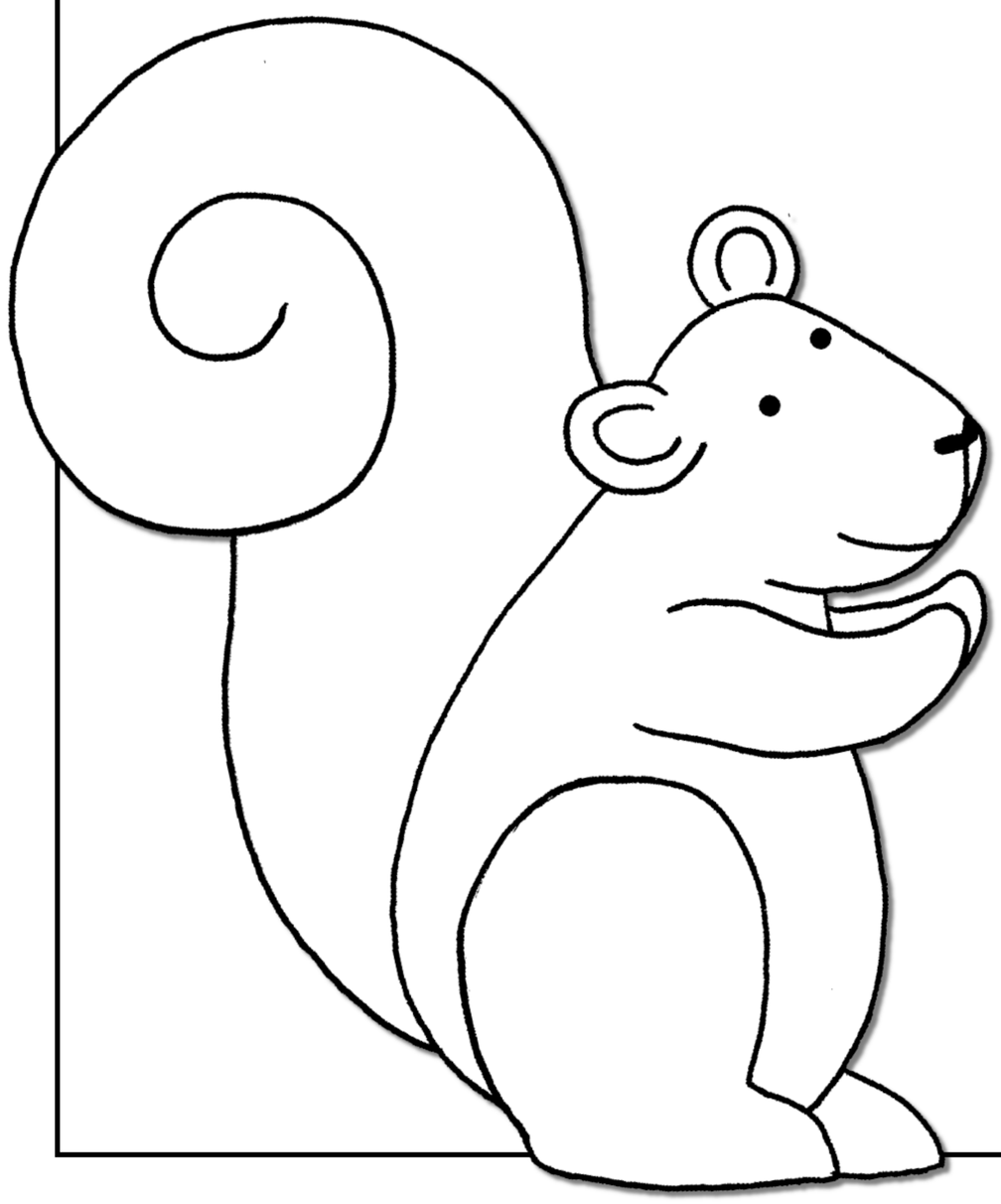

17

+ 6

_____

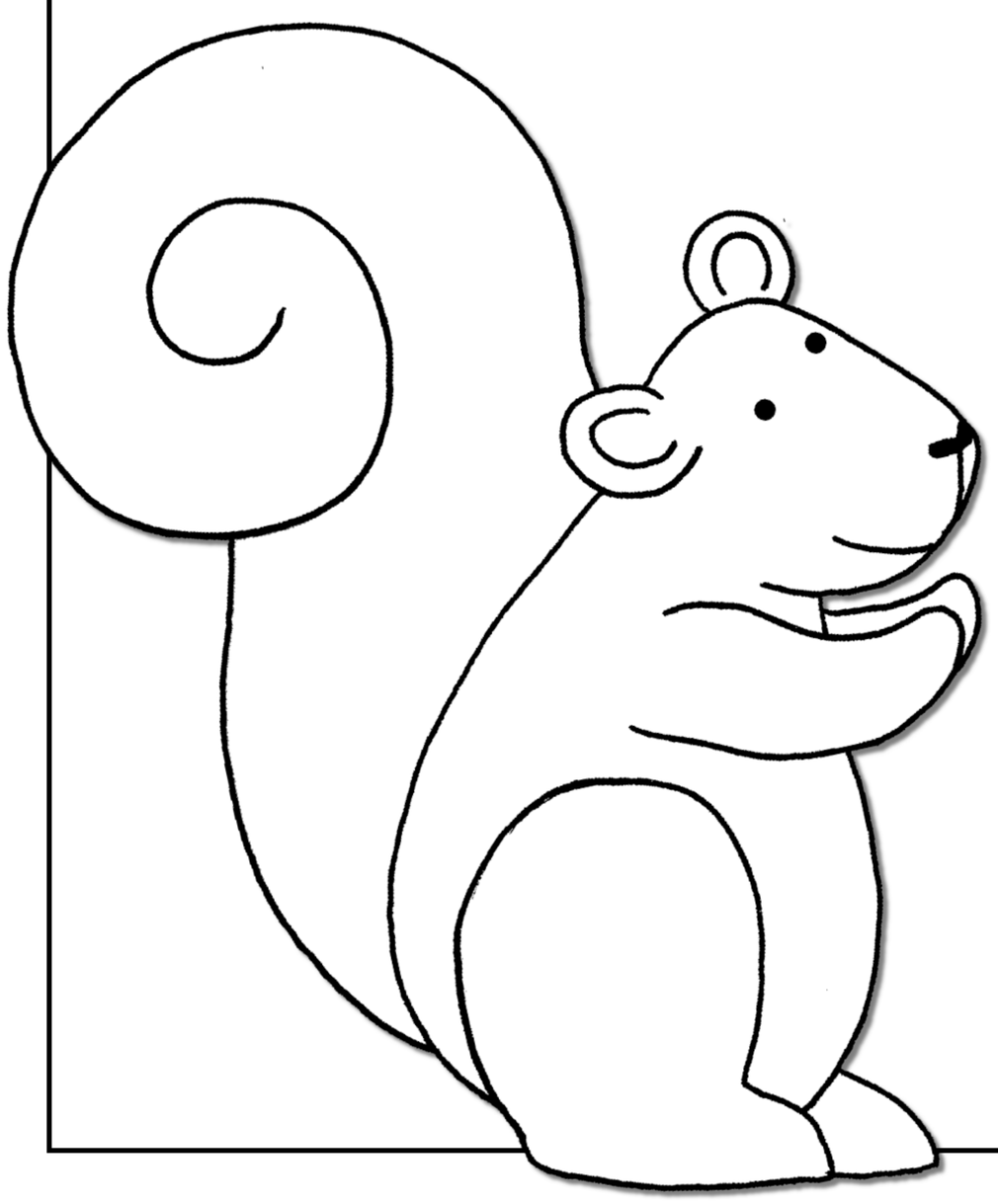

10

+ 3

_____

© A to Z Teacher Stuff, LLC All Rights Reserved.

Free Printables @

atozteacherstuff.com

Squirrel Acorn Math Mat

Place the correct number of acorns on the math mats to solve the math problems.

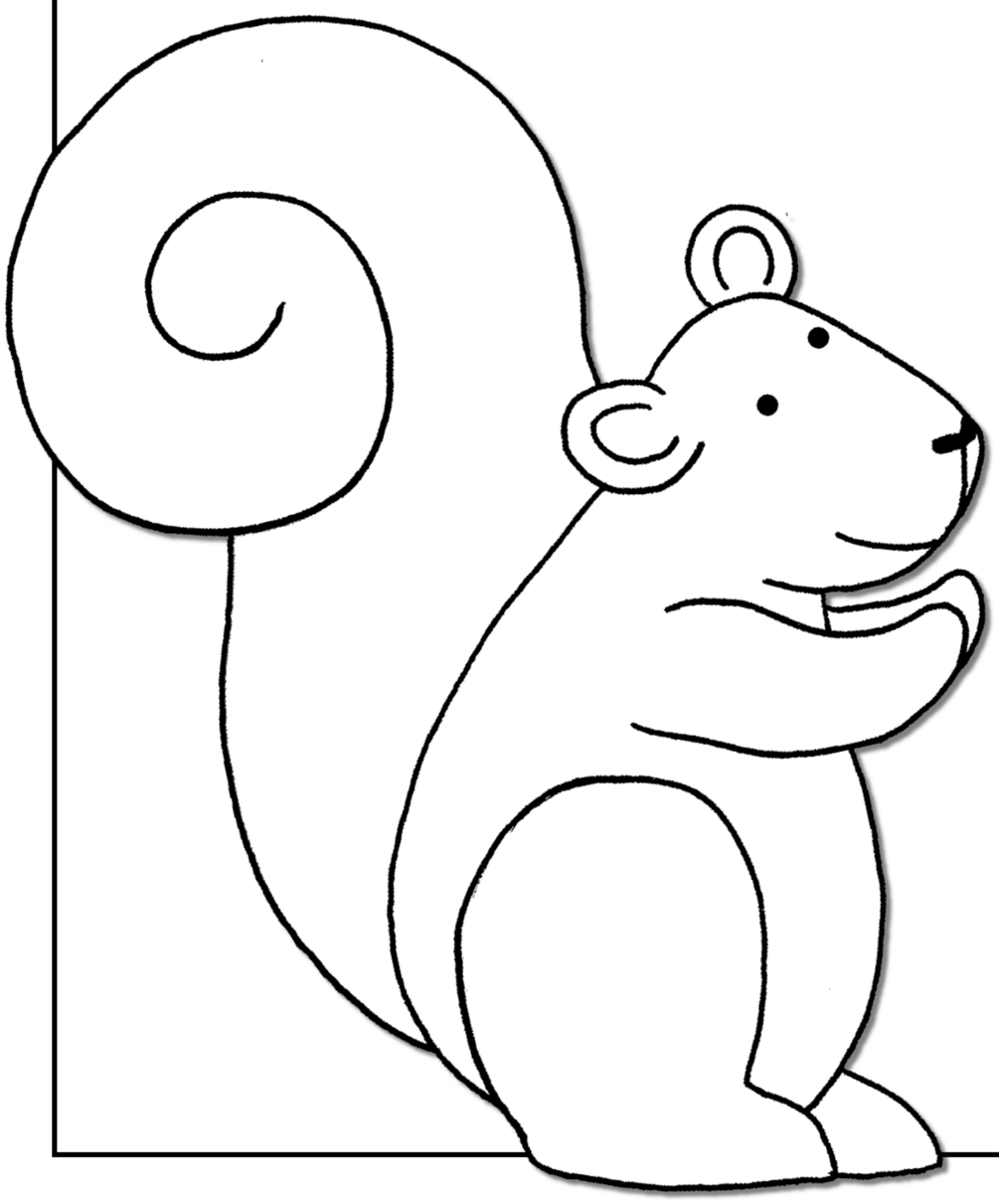

52

\- 36

_____

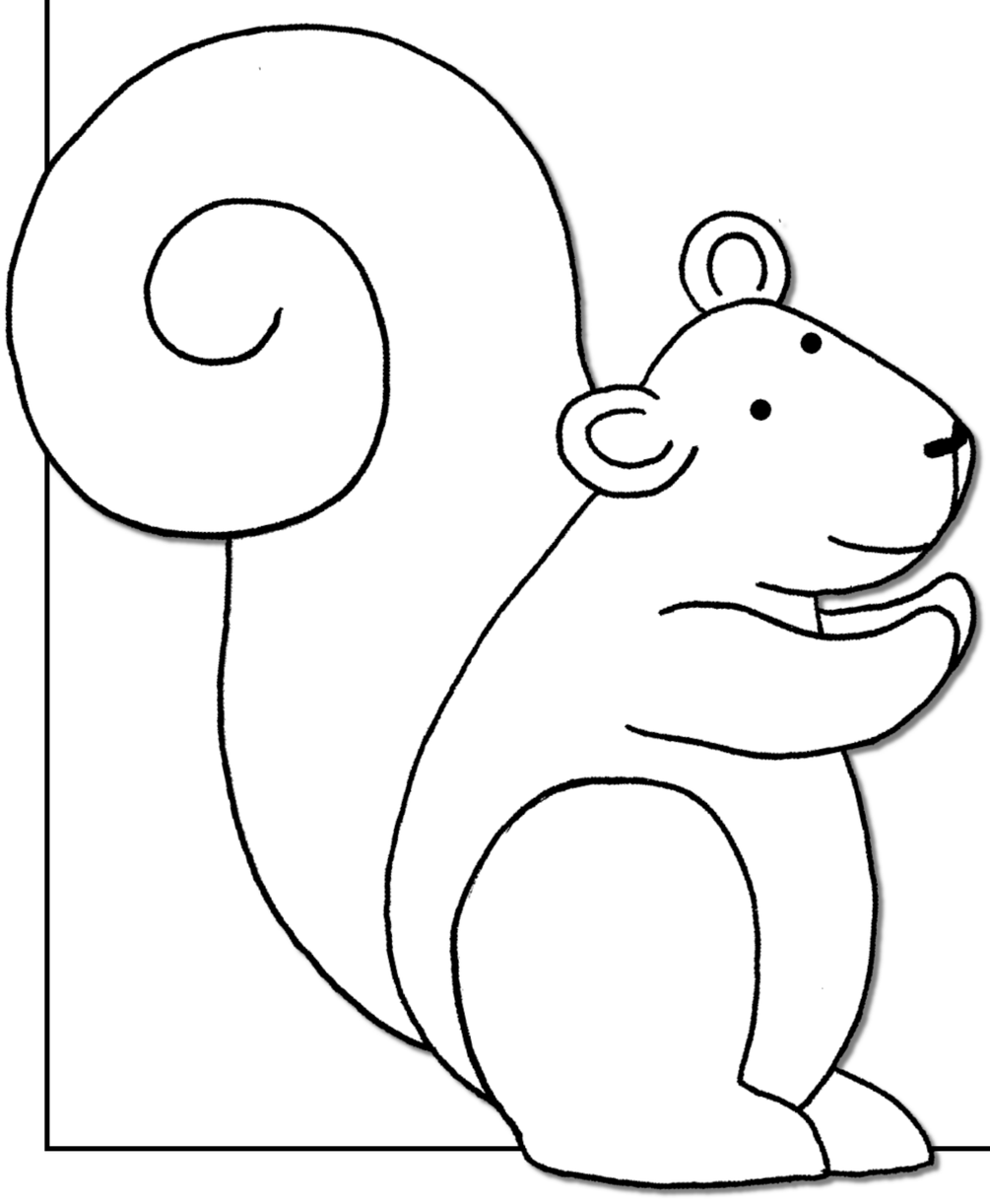

24

\- 18

_____

© A to Z Teacher Stuff, LLC All Rights Reserved.

Free Printables @

atozteacherstuff.com

Squirrel Acorn Math Mat

Place the correct number of acorns on the math mats to solve the math problems.

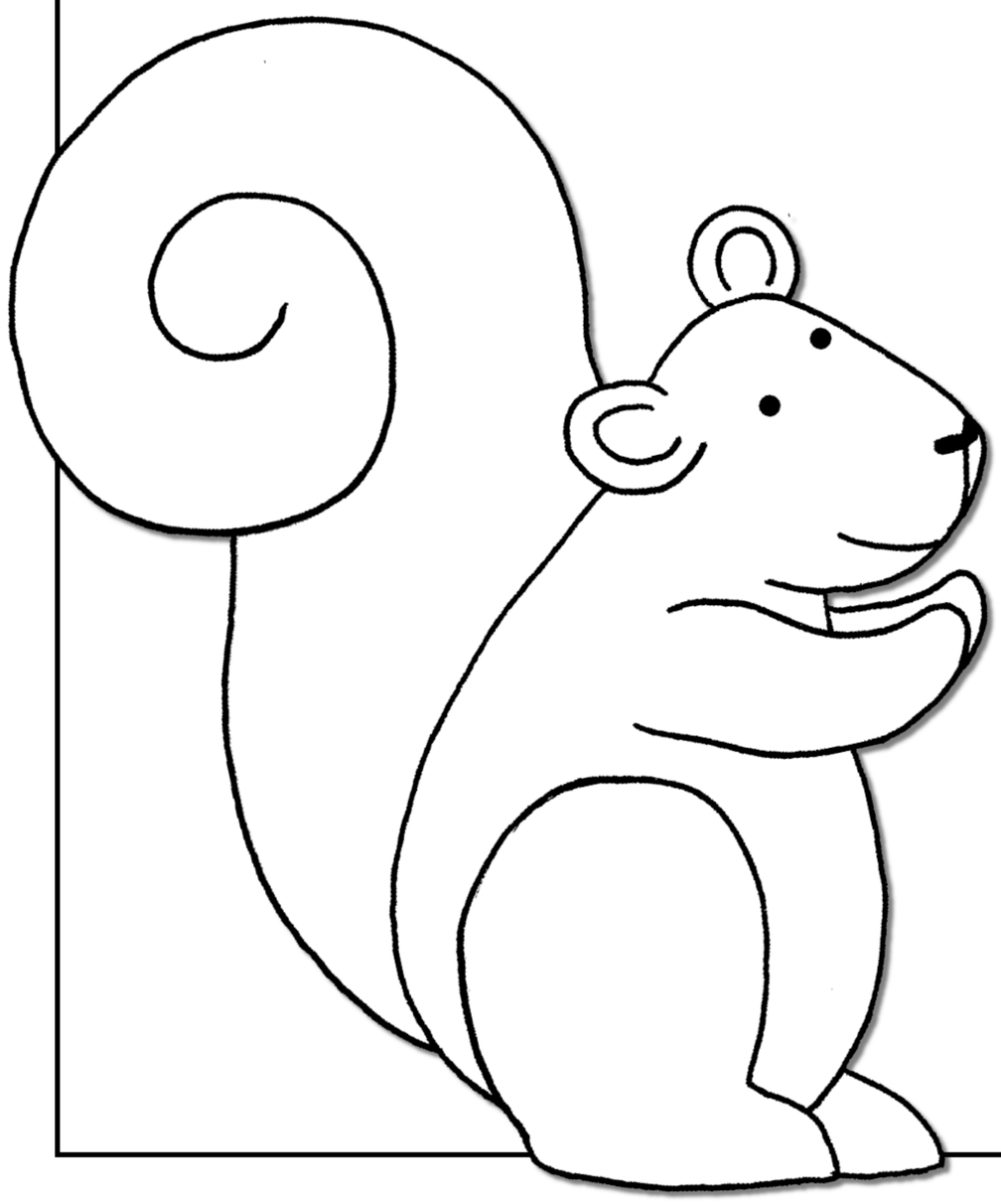

32

-12

_____

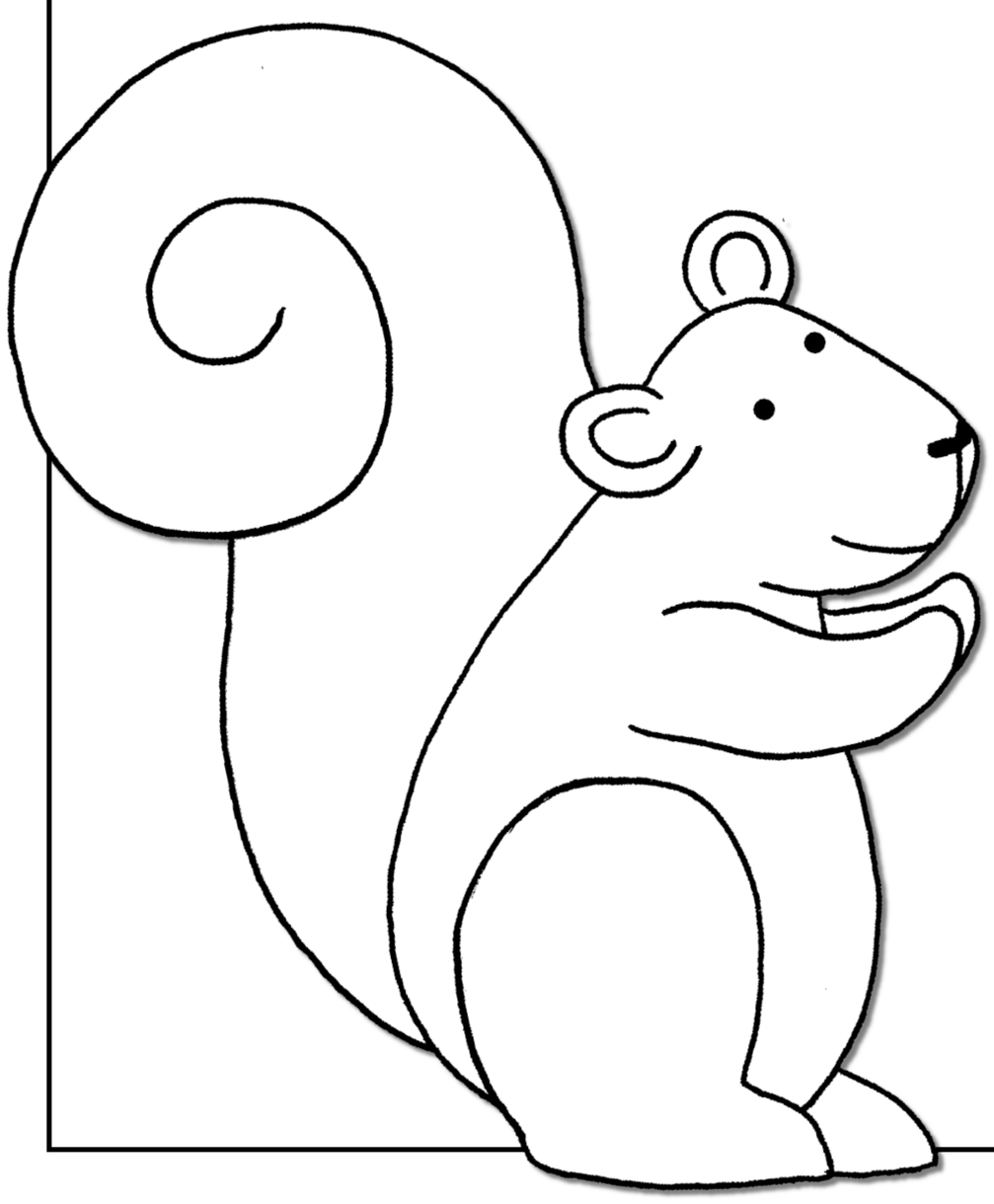

48

-34

_____

© A to Z Teacher Stuff, LLC All Rights Reserved.

Free Printables @

atozteacherstuff.com

Squirrel Acorn Math Mat

Place the correct number of acorns on the math mats to solve the math problems.

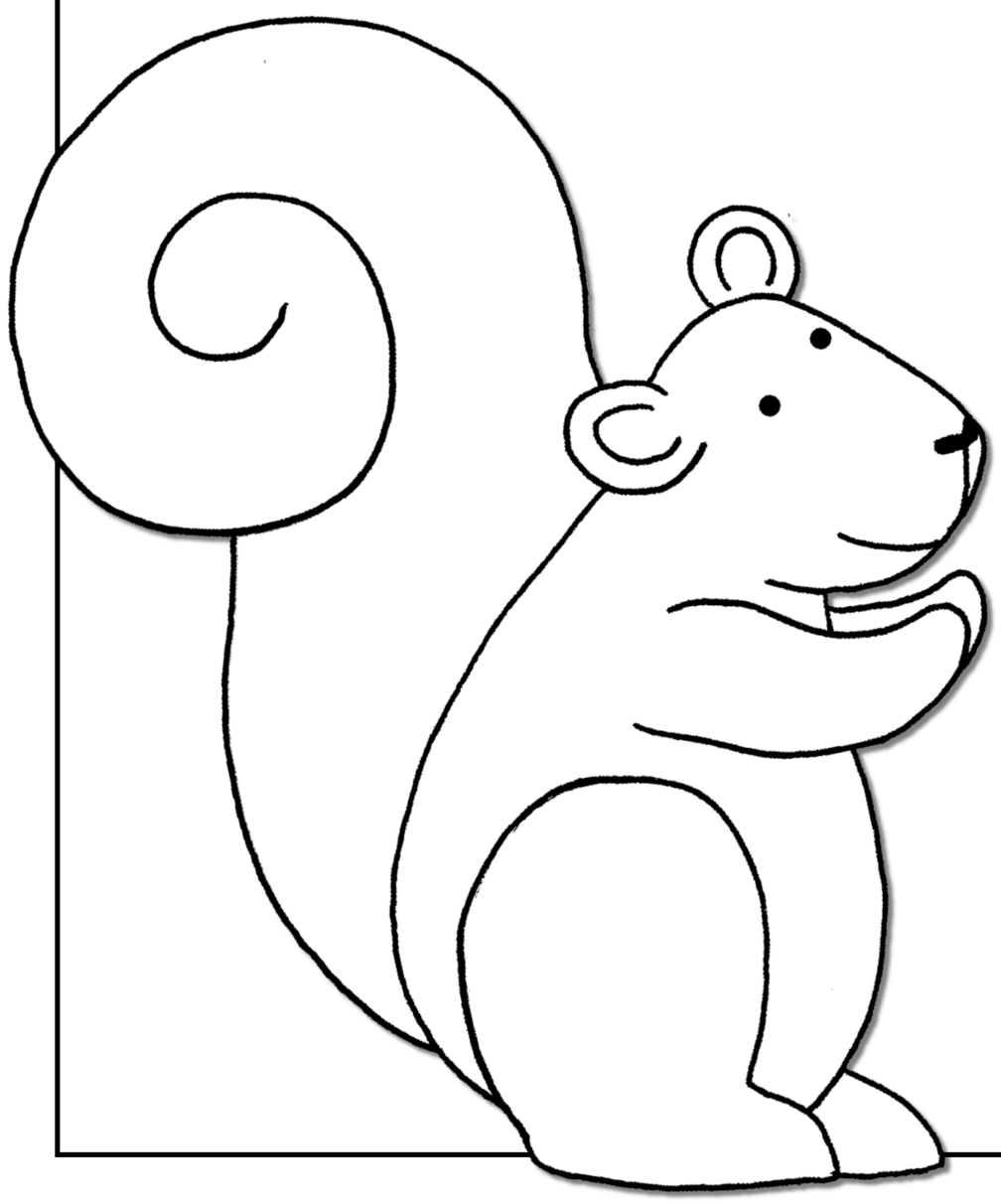

26

-13

_____

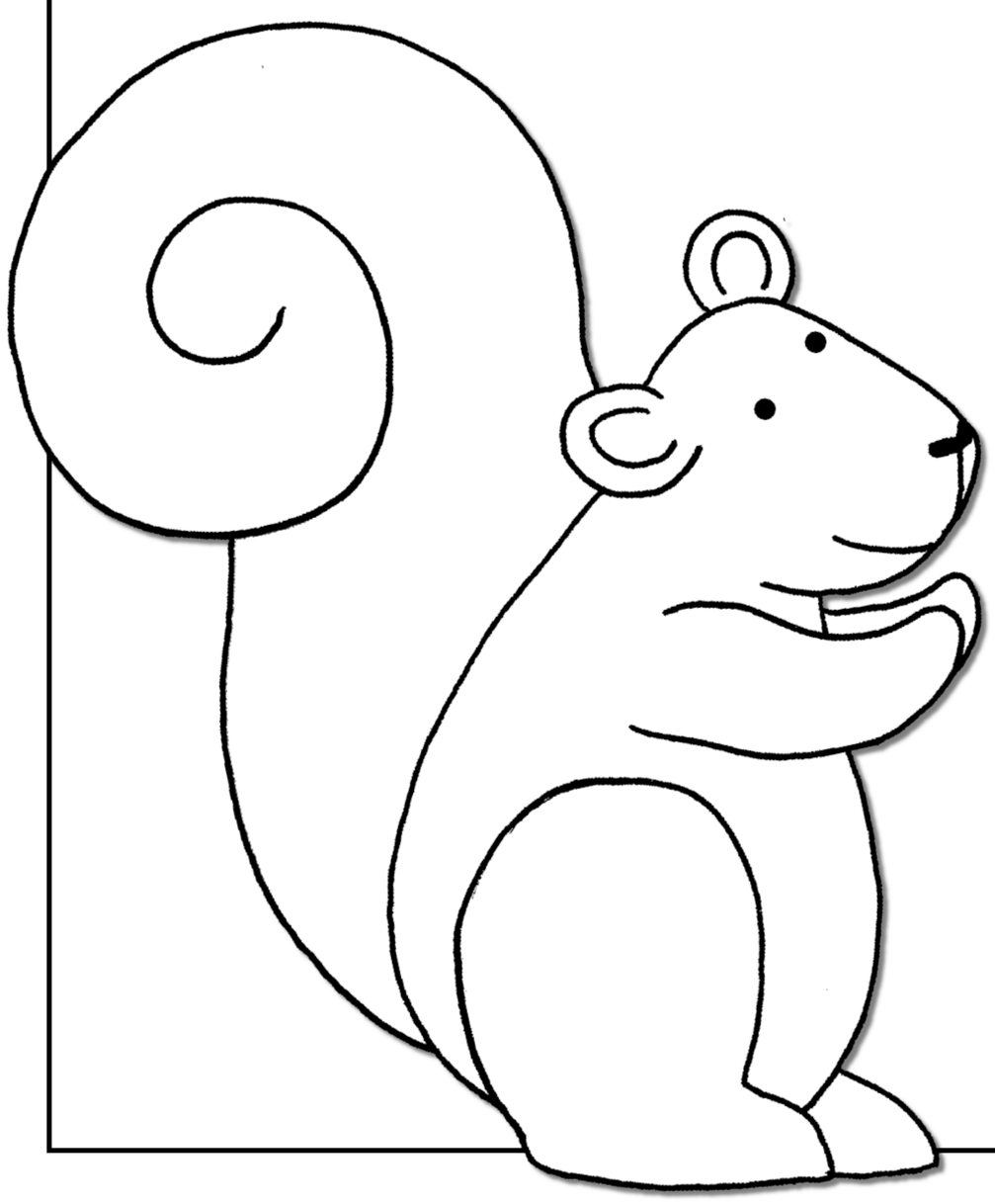

37

-15

_____

© A to Z Teacher Stuff, LLC All Rights Reserved.

Free Printables @

atozteacherstuff.com

Squirrel Acorn Math Mat

Place the correct number of acorns on the math mats to solve the math problems.

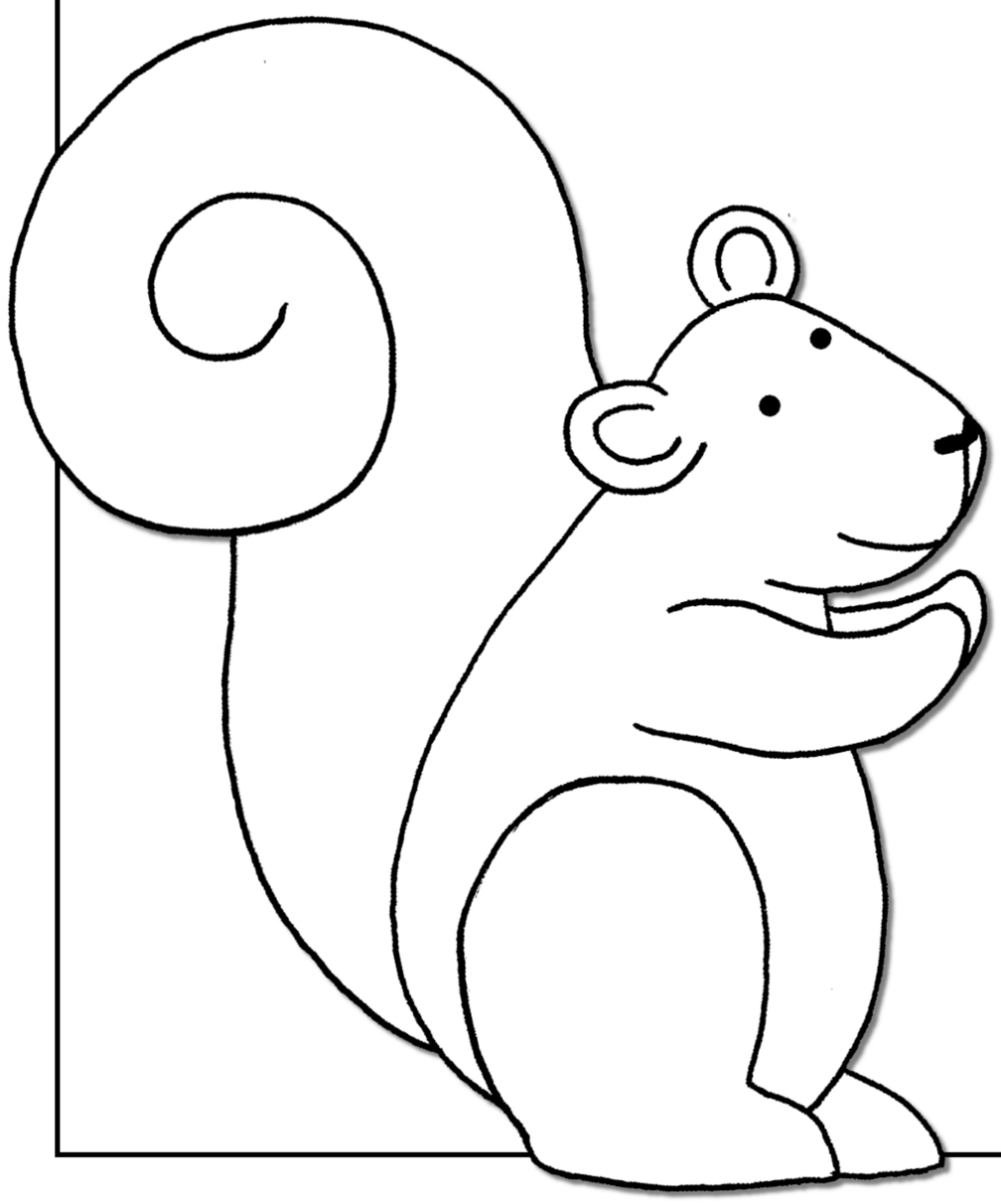

17

-10

_____

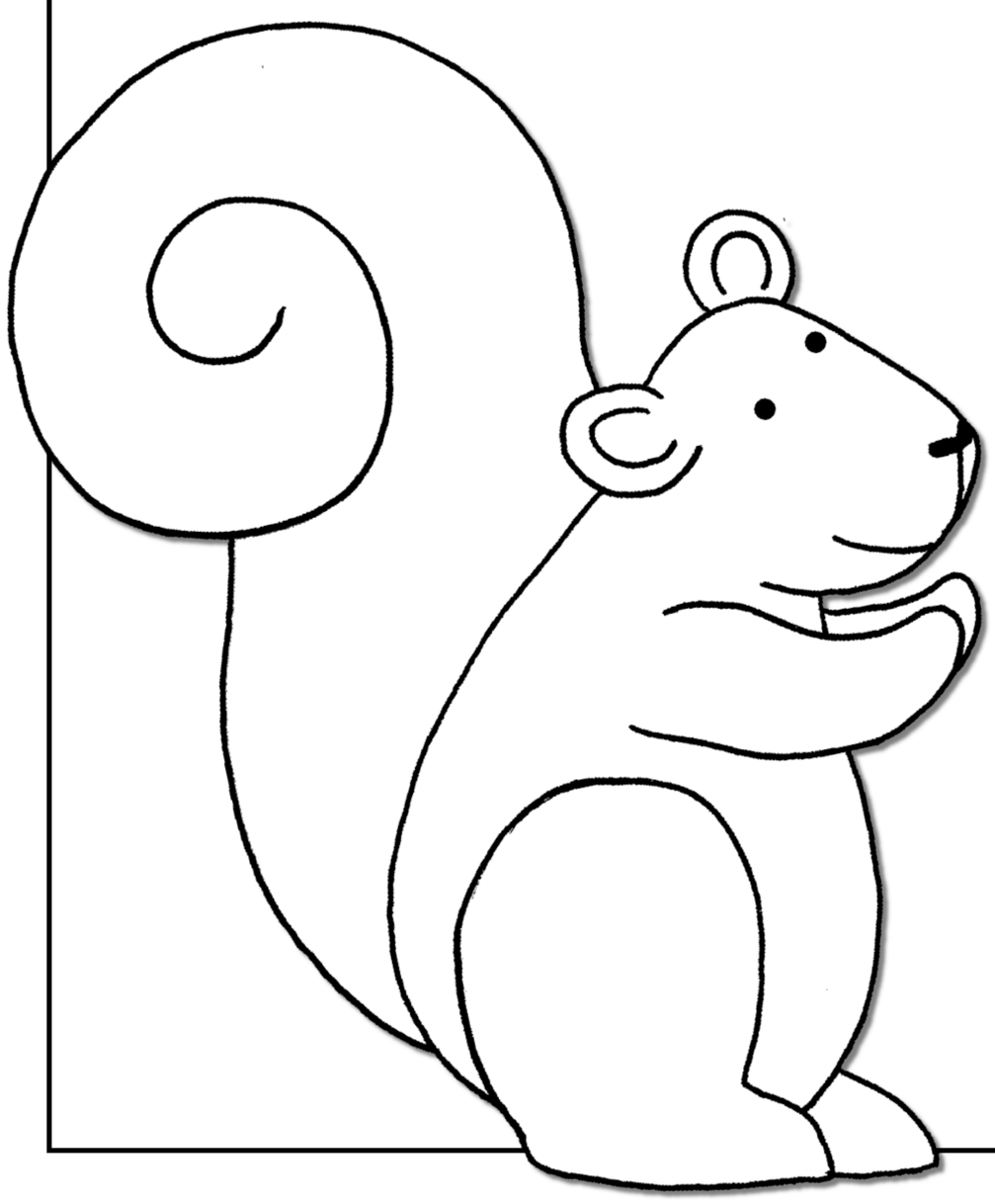

14

- 8

_____

© A to Z Teacher Stuff, LLC All Rights Reserved.

Free Printables @

atozteacherstuff.com

Squirrel Acorn Math Mat

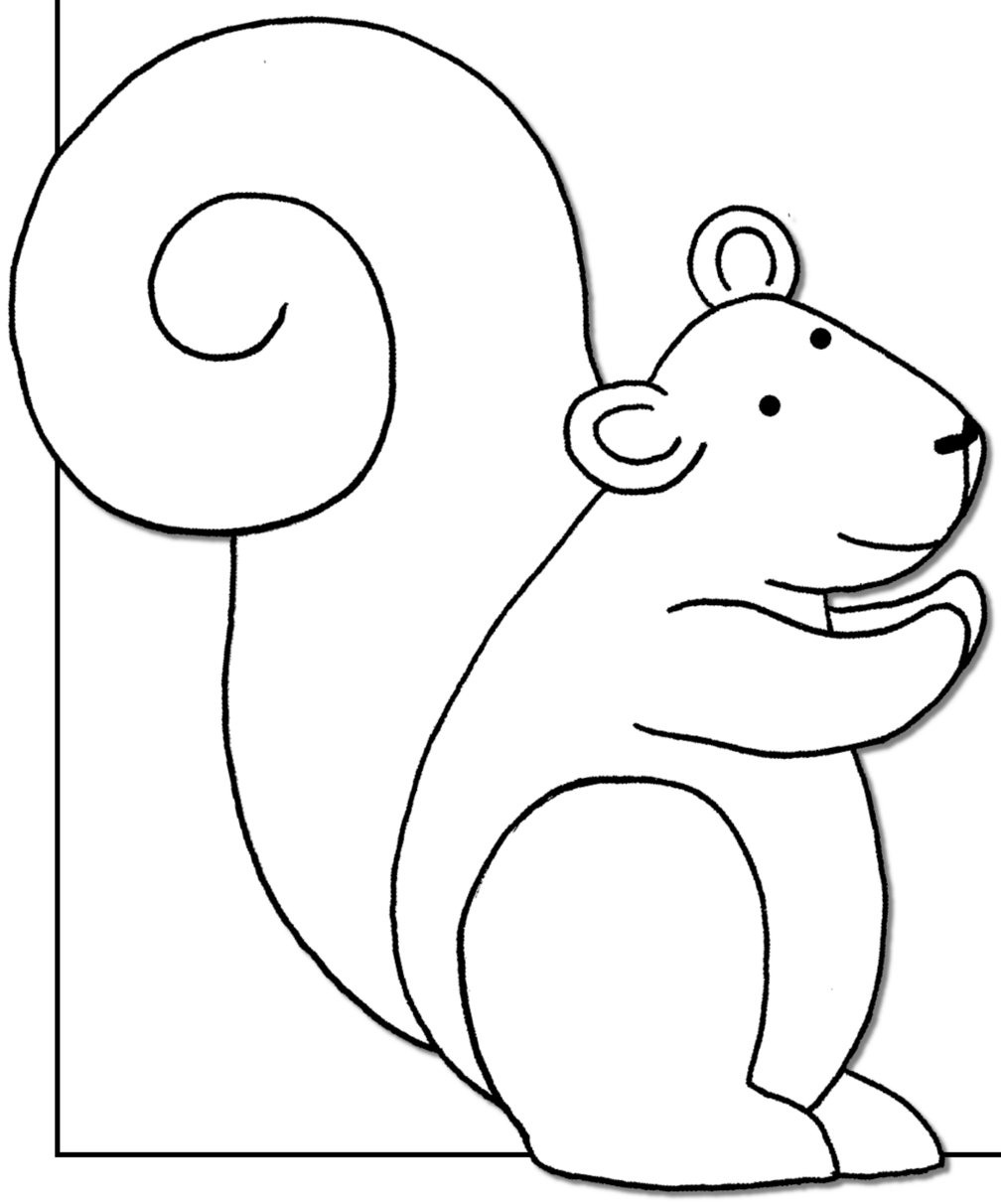

Place the correct number of acorns on the math mats to solve the math problems.

50

-27

_____

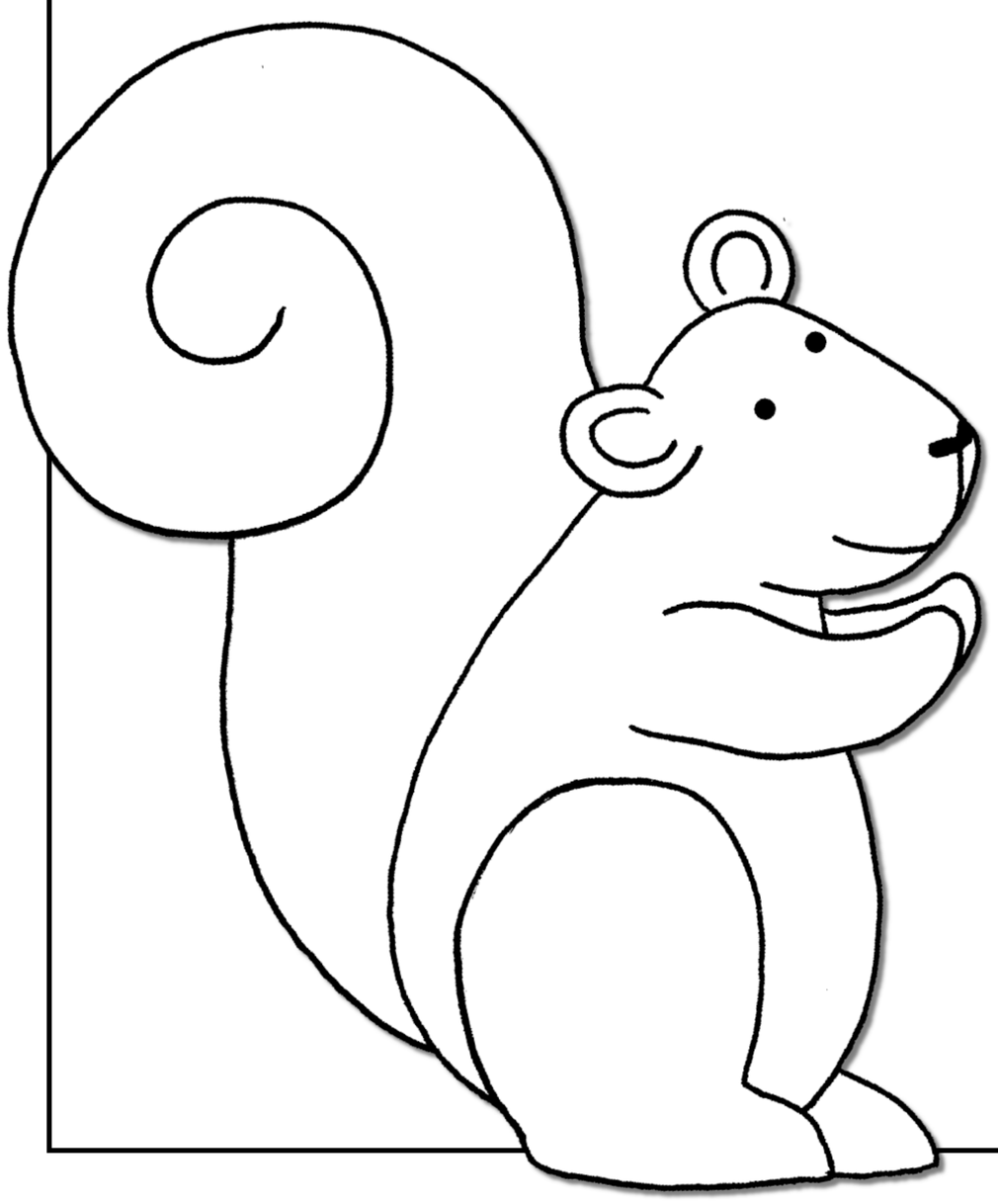

15

- 3

_____

© A to Z Teacher Stuff, LLC All Rights Reserved.

Free Printables @

atozteacherstuff.com

Squirrel Acorn Math Mat

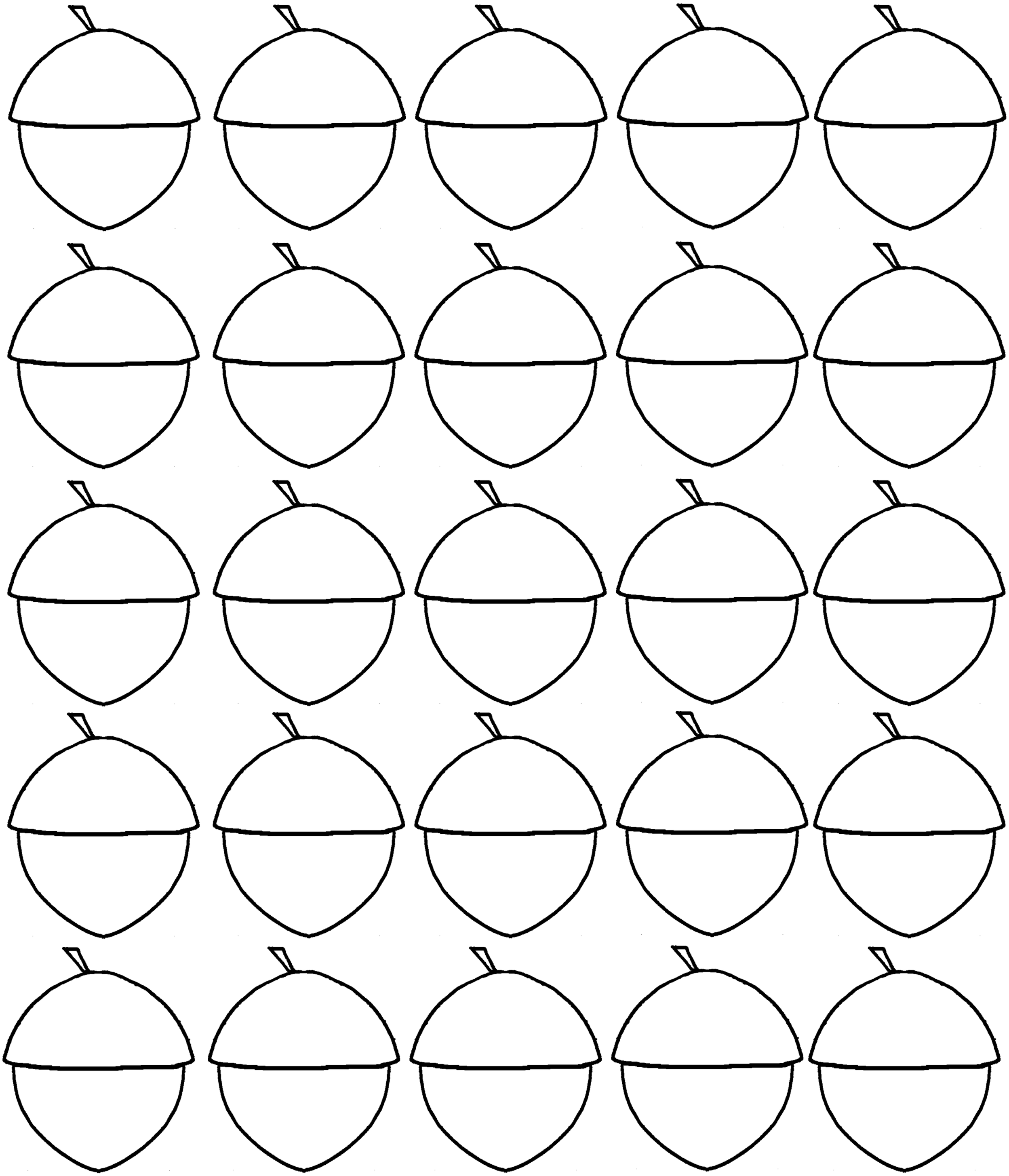

Place the correct number of acorns on the math mats to solve the math problems.

© A to Z Teacher Stuff, LLC All Rights Reserved.