Name: Date:

Area

How can you tell if there's an elephant in your sandwich? You can't pick it up.

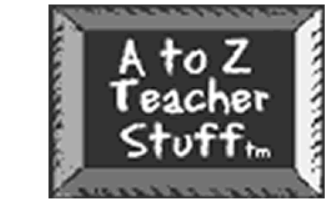

Using the given measurements, find the area of each rectangle.

www.atozteacherstuff.com

1

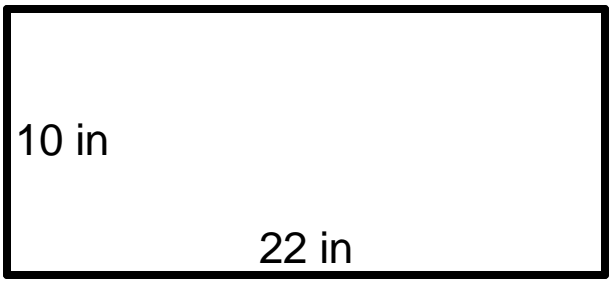

2

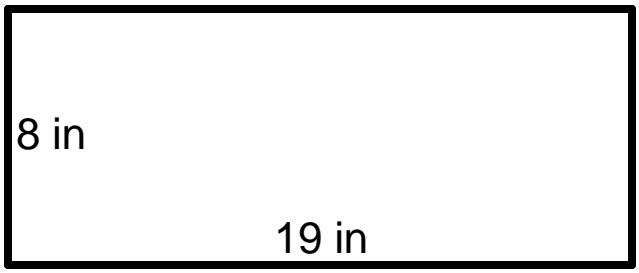

3

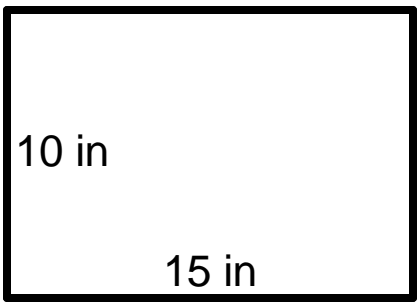

4

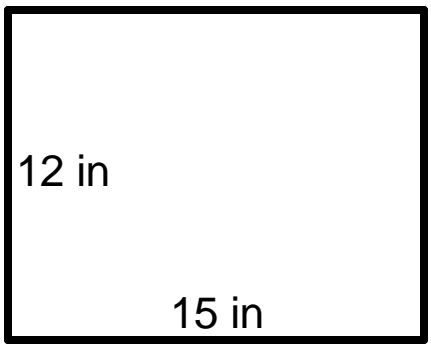

5

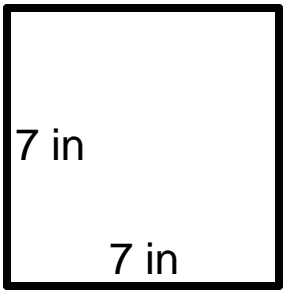

6

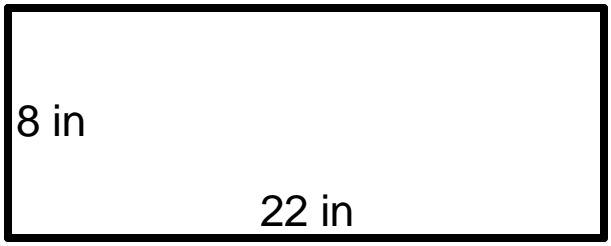

© A to Z Teacher Stuff, LLC * www.atozteacherstuff.com

Score:

Name: Date:

Area

How can you tell if there's an elephant in your sandwich? You can't pick it up.

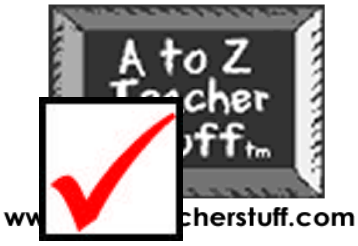

Using the given measurements, find the area of each rectangle.

① A=220in²

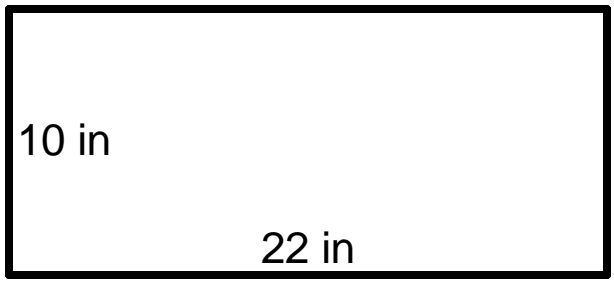

② A=152in²

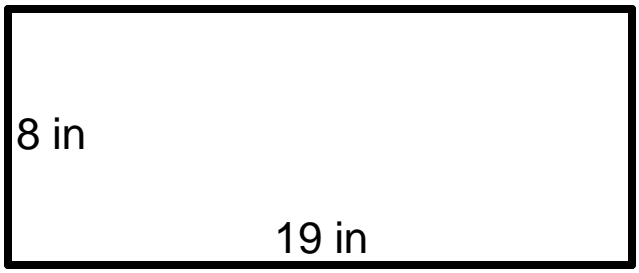

③ A=150in²

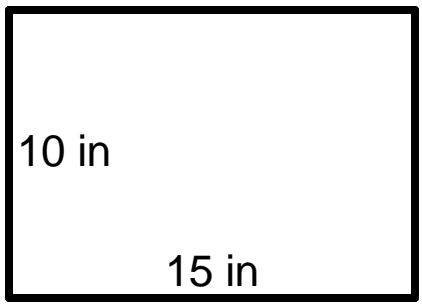

④ A=180in²

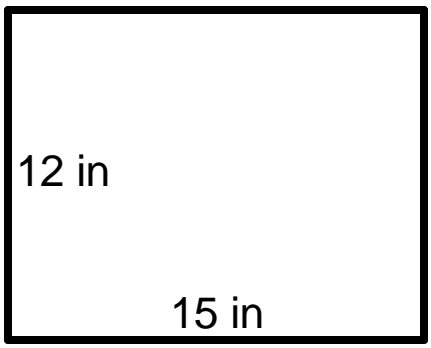

⑤ A=49in²

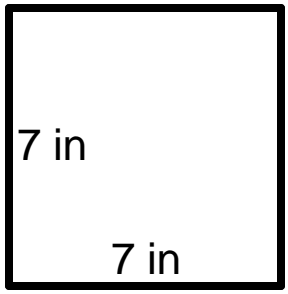

⑥

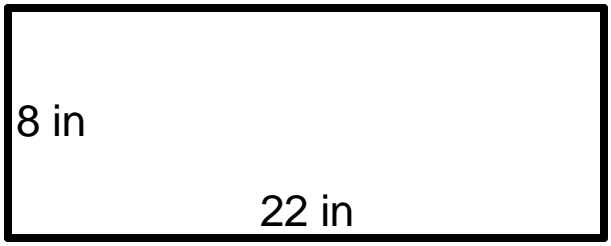

A=176in²

© A to Z Teacher Stuff, LLC * www.atozteacherstuff.com

Score: